June 2026

Dear Parents,

Welcome to First Grade! I am looking forward to being your child's teacher during this coming school year. Spending time this summer reviewing Kindergarten literacy and math concepts and skills will be beneficial to your child and is the key to a smooth transition into First Grade.

I am attaching your child's summer assignment, "Sweet Summertime: My Little Packet of Review Activities." My suggestion is to have your child complete a portion of this packet each week in July and August to avoid the "summer slide." Please correct the assignments together and return them to school on our first day back.

The July and August reading log sheets are OPTIONAL tools for motivating your child to read, and your child will earn a prize for completing and returning these along with the summer packet. (We will continue with this reading log tradition throughout the school year.)

I have posted additional summer homework information on the First Grade website, including prayers and ideas for selecting books. On the back of this letter, you'll also find suggestions for IXL assignments that can boost your child's literacy and math skills! Please email me at jmartel@sfxacushnet.com with any questions. Have a fun and safe summer!

God Bless,

Mrs. Jennie Martel

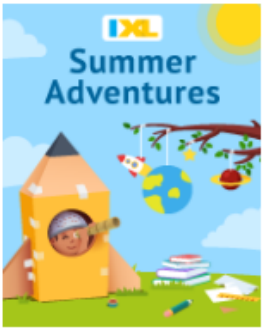

IXL Summer Adventures

K - 8th

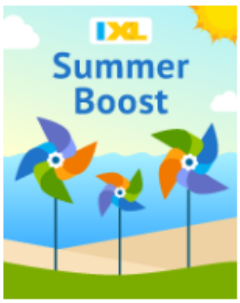

IXL Summer Boost: Language Arts

K - 12th

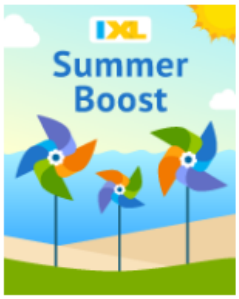

IXL Summer Boost: Math

K - Calc

Sweet SUMMERTIME

My little packet of review activities!

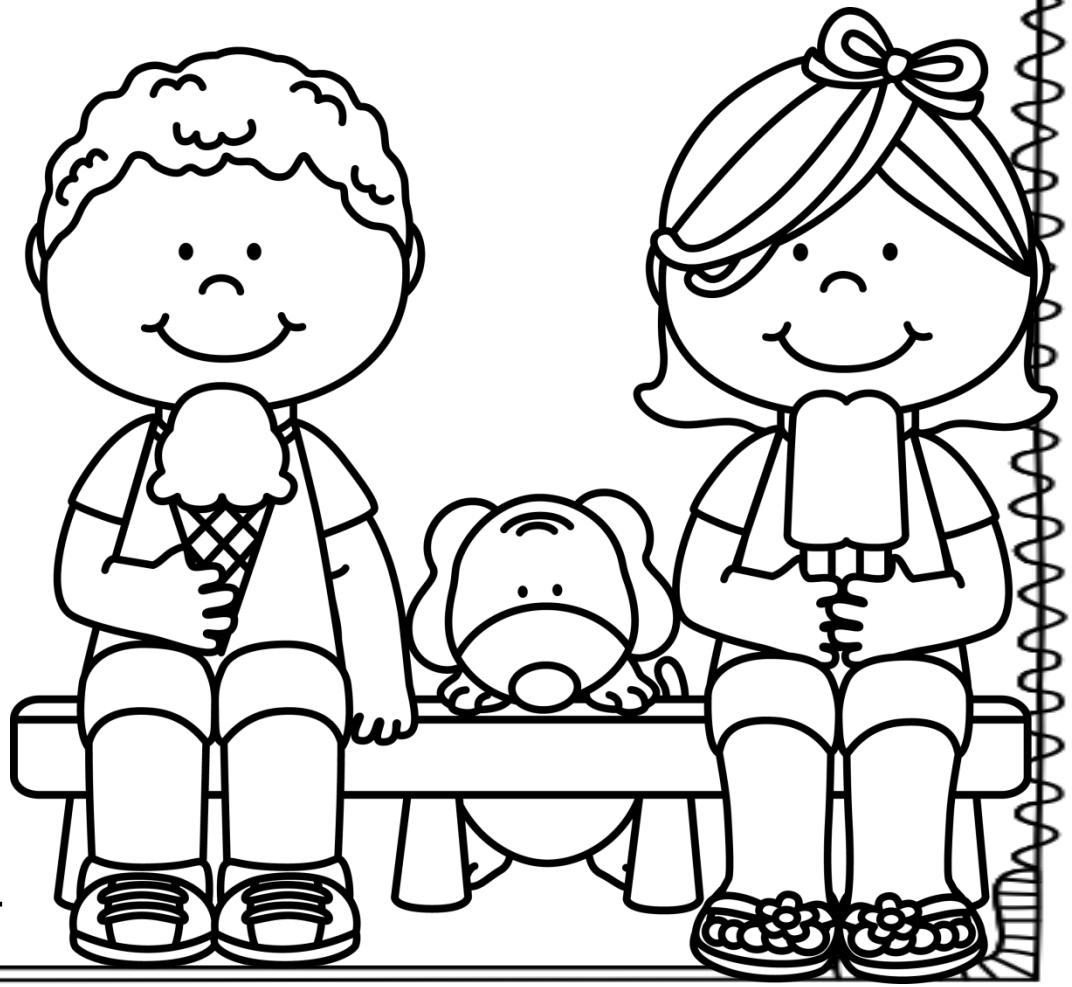

This packet belongs to:

_____

BLOWING
cvce words

Name:_____

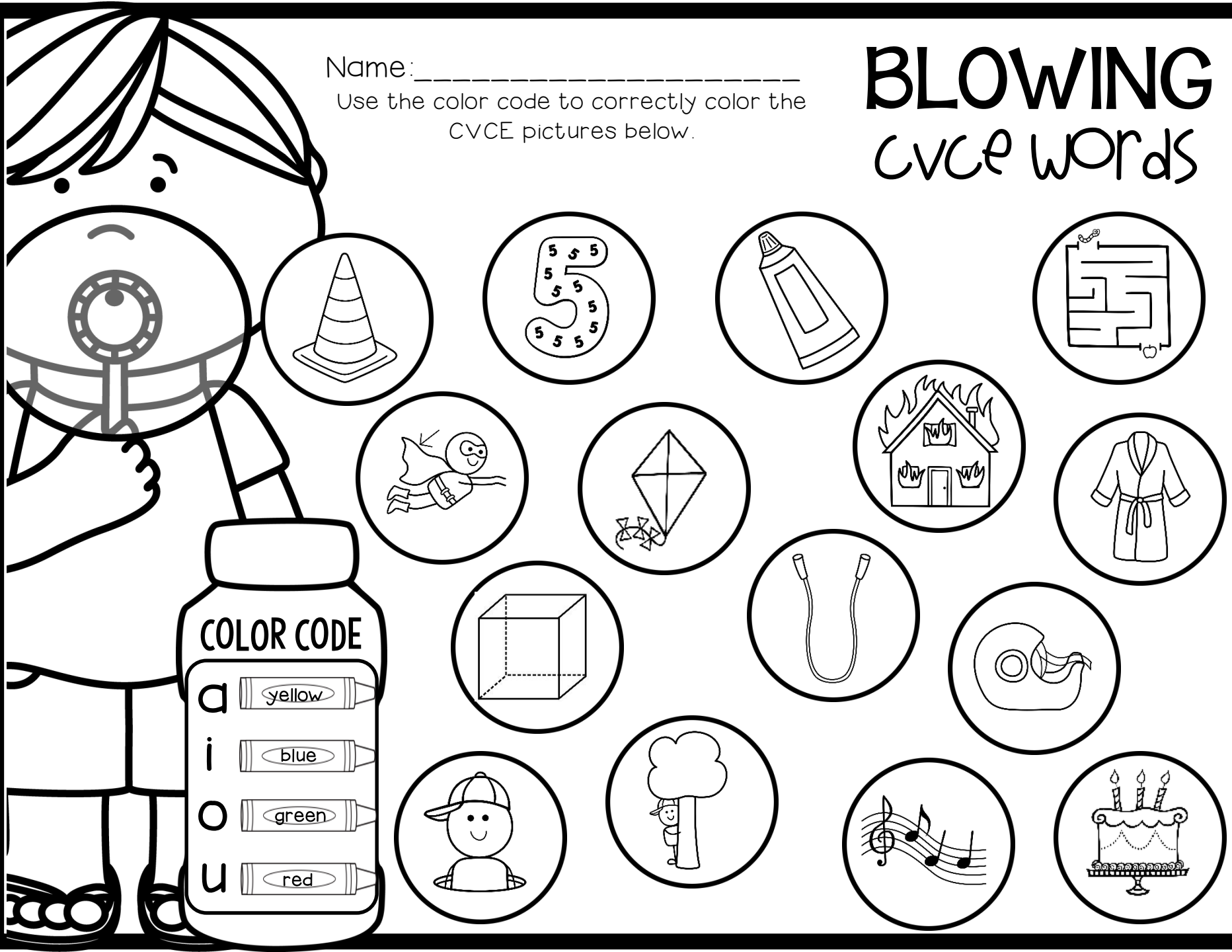

Use the color code to correctly color the CVCE pictures below.

Cara Carroll 2014

Name:_____

Look at the r blend pictures below to determine the sound you hear at the beginning and color the box that matches.

Beach Ball Blends

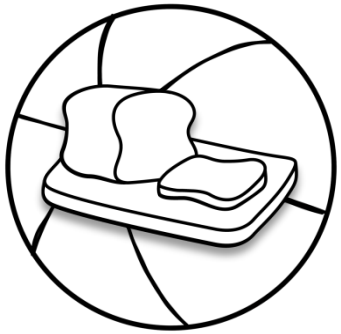

fr	br	gr	pr

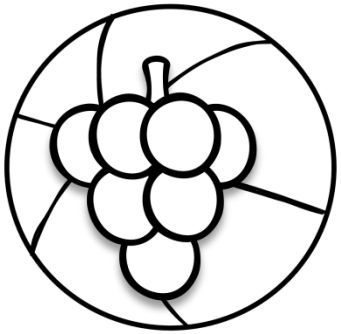

gr	pr	fr	cr

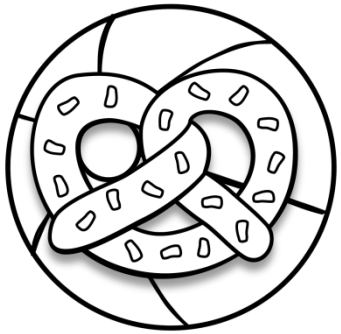

br	gr	pr	cr

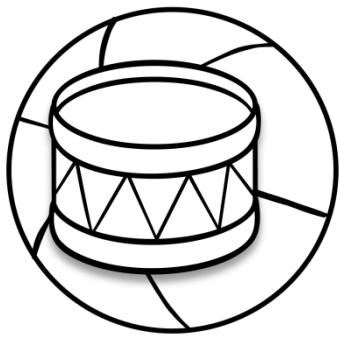

dr	gr	pr	br

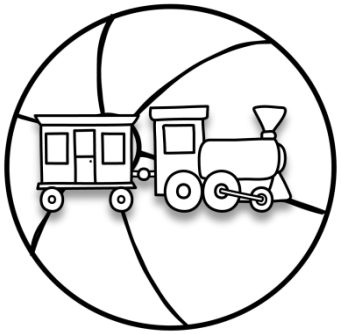

cr	tr	gr	pr

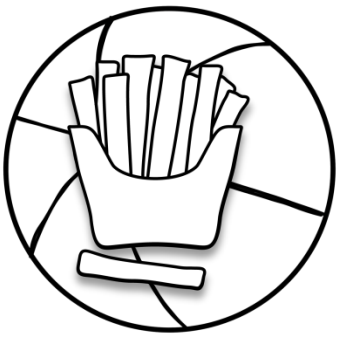

fr	gr	cr	dr

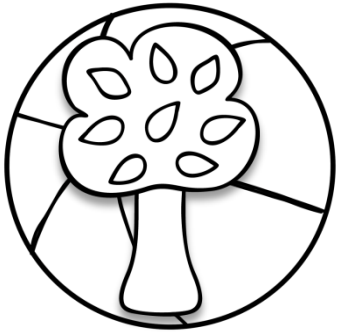

fr	cr	tr	pr

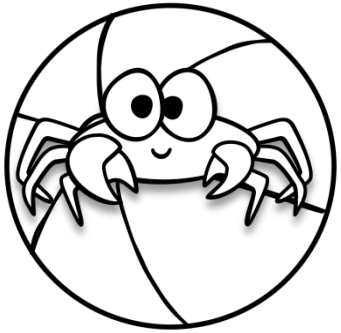

br	fr	gr	cr

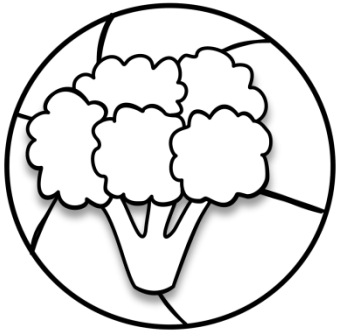

br	tr	br	pr

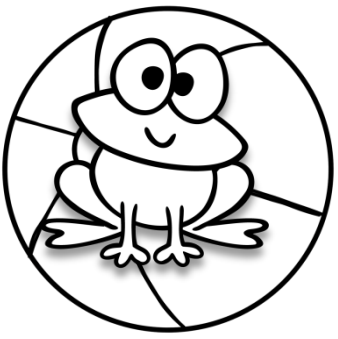

gr	fr	cr	br

Cara Carroll 2014

Name _____

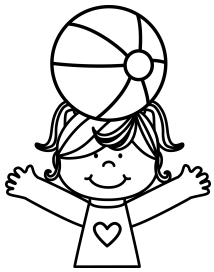

Sentence Fun

Directions: Read the sentence and fill in the missing word using the word bank.

log	mud	sun	van	dig
bed	cot	pen	bag	tub

1. My pig is in the _____. 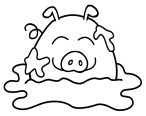
2. I go to the park in a _____. 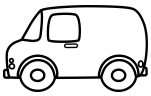
3. My dad has a red _____. 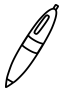
4. I take a nap on my _____. 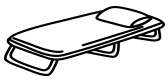
5. I can take a bath in the _____. 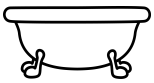
6. The frog is on the _____. 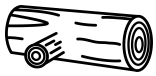
7. My ball is in the _____. 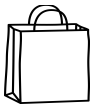
8. The dog is on my _____. 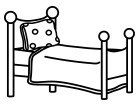
9. My job is to _____. 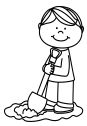
10. I see the hot _____. 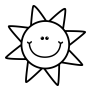

© Kindergarten Smarts

Name: _____

Reading Comprehension

Directions: Read the text 3 times for fluency and color the stars.

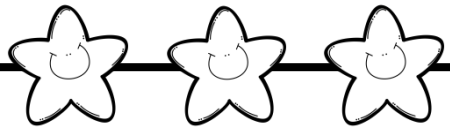

I like summer the best. I can go look for bugs. I can play at the park. I can swim at the pool.

1.

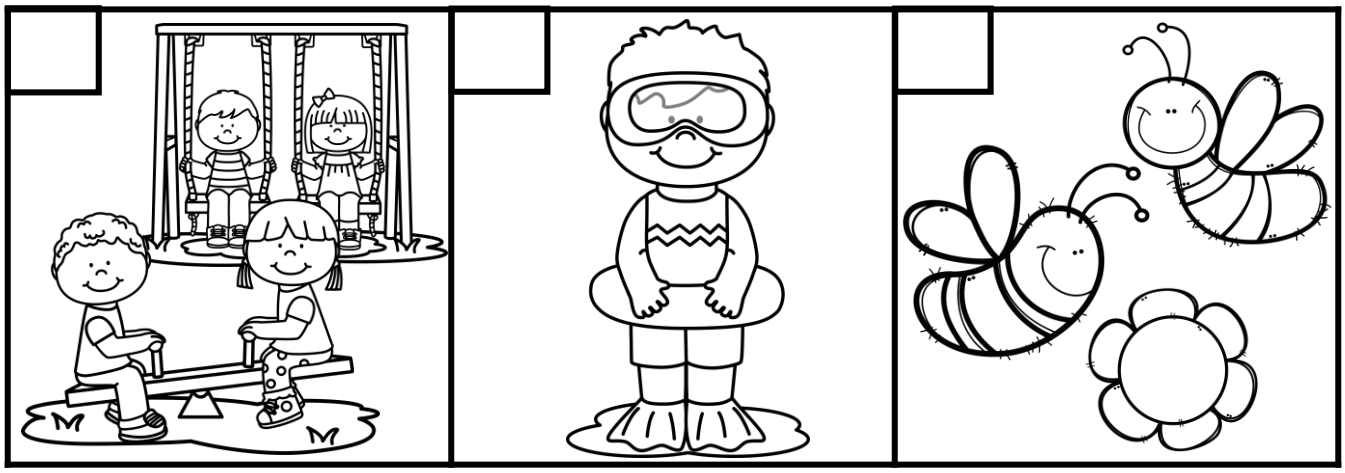

Put the events in order: Write 1, 2, or 3 in the box.

2. Write 3 things I can do in the summer?

1. _____
2. _____
3. _____

3. What season do I like best?

a. summer

b. fall

c. winter

©Teaching Bilfizzcend 2016

Name: _____

Help Fix the Sentence!

© Danielle Mastandrea

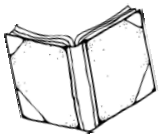

Read the Sentence:

my dAd is in the pool

Fix the Sentence:

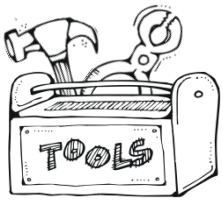

*Use correct capitalization, spaces, lowercase letters, spelling & punctuation.

_____

_____

_____

_____

_____

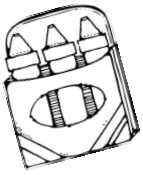

Illustrate the Sentence:

Checked by my friend:

SOLIDS in the SAND

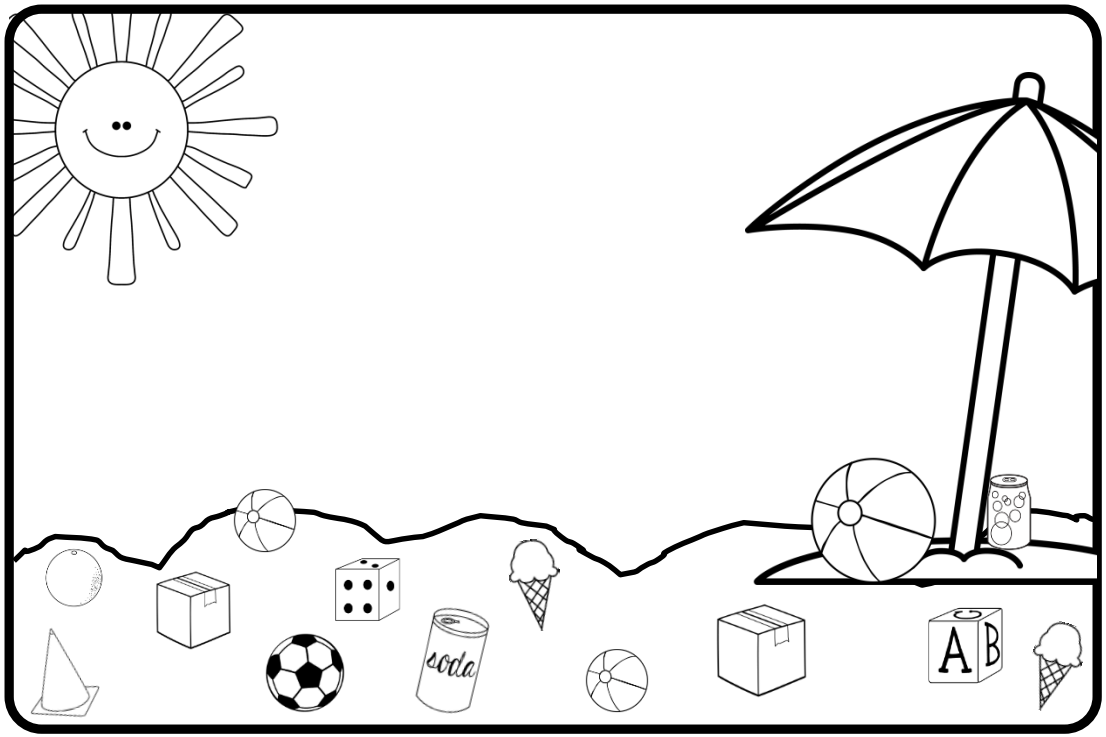

Name:_____

Count the solid shapes in the sand and graph.
Answer the questions below.

sphere	cylinder	cube	cone

Circle the solid shape found the MOST:

Circle the solid shape with the GREATER amount:

Circle the solid shape found the LEAST:

Circle the solid shape with the GREATER amount:

Cara Carroll 2014

Name:_____

What's the Missing Number?

1	2	3	4	5	6	7	8	9	10
11		13	14	15	16	17	18	19	20
21	22	23	24	25		27	28	29	30
31	32	33	34	35	36	37	38	39	
41	42	43	44	45	46	47	48	49	50
51	52	53		55	56	57	58	59	60
61	62	63	64	65	66	67	68		70
71	72	73	74	75	76		78	79	80
81	82	83	84	85		87	88	89	90
	92	93	94	95	96	97	98	99	100

= ☐ = ☐ = ☐ = ☐

= ☐ = ☐ = ☐ = ☐

©Karly's Kinders 2018

A Day at the Beach
ADDITION

Name:_____

Write the equations in the blank addend/sum spaces in the boxes below.

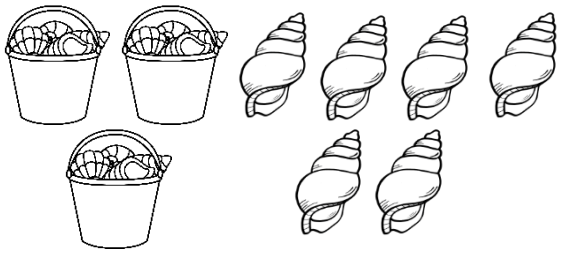

_____ + _____ = _____

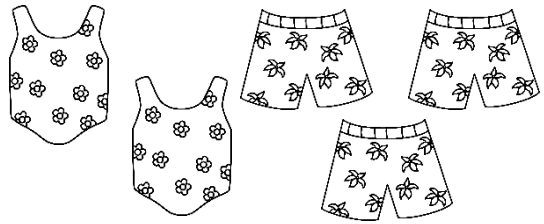

_____ + _____ = _____

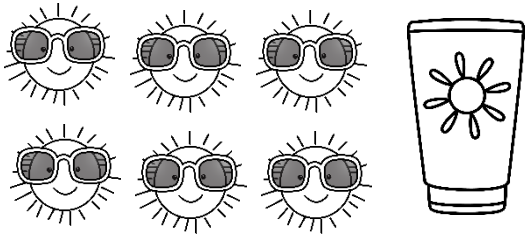

_____ + _____ = _____

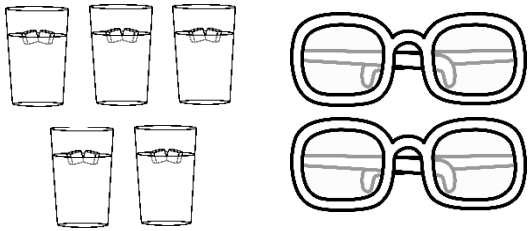

_____ + _____ = _____

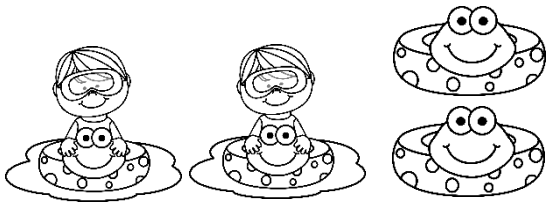

_____ + _____ = _____

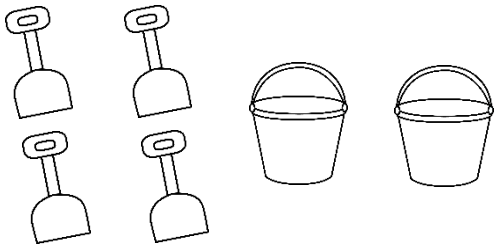

_____ + _____ = _____

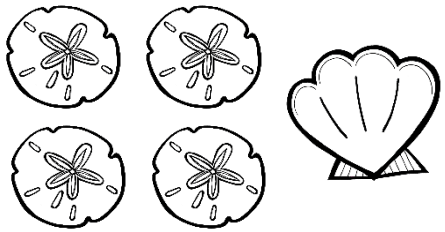

_____ + _____ = _____

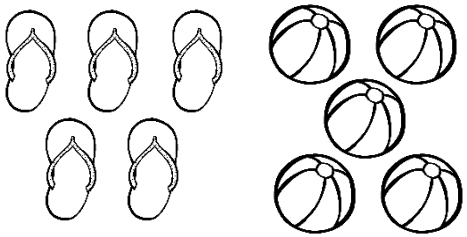

_____ + _____ = _____

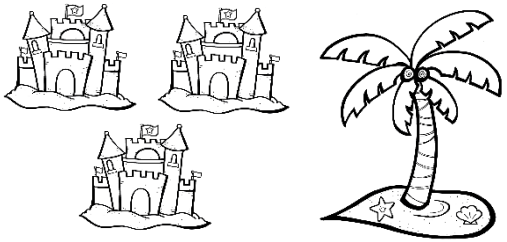

_____ + _____ = _____

Cara Carroll 2014

Name:_____

Solve the subtraction problems below and write the difference under the line. Use the seashells as counters for help.

SEASHELL Subtraction

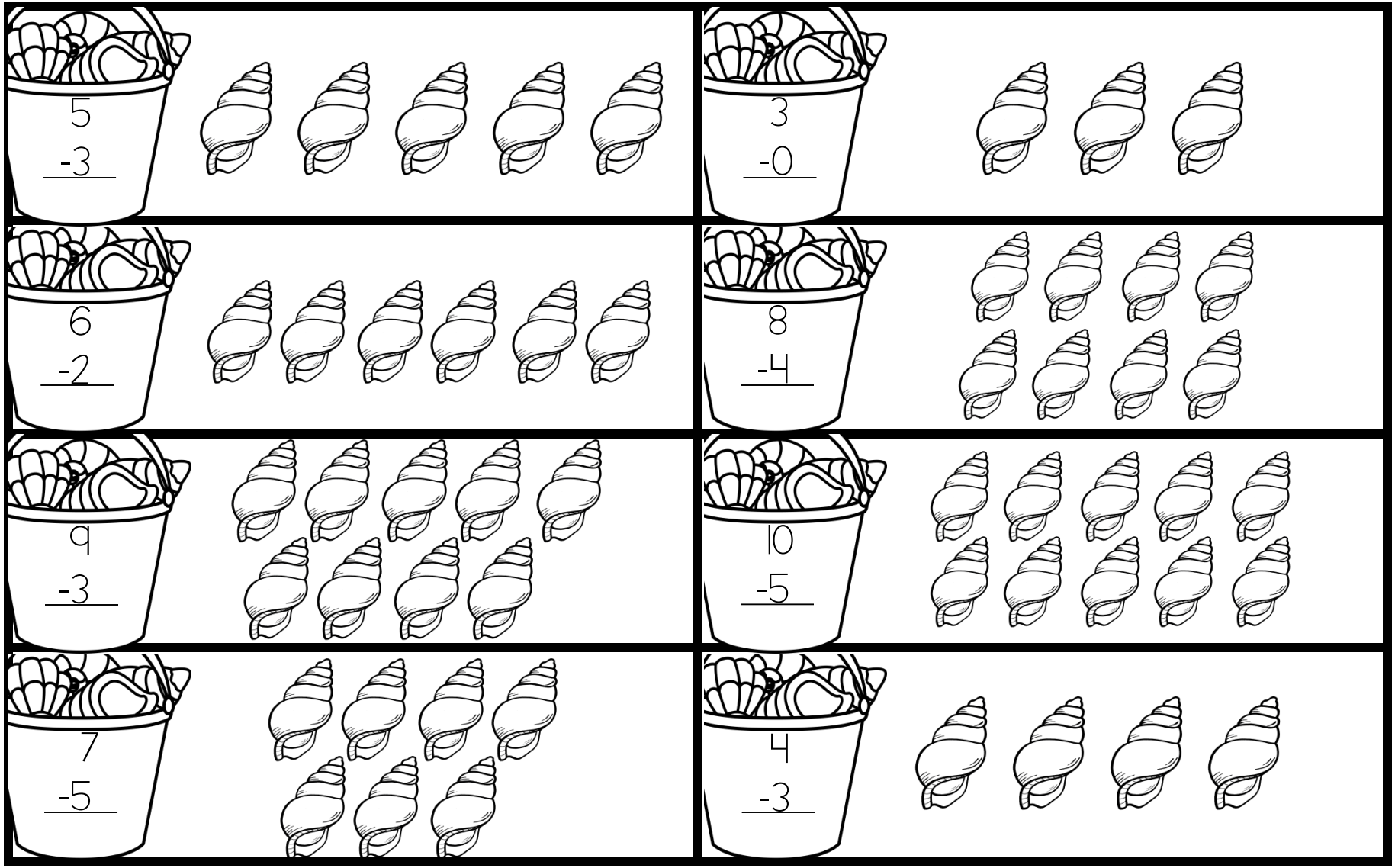

Cara Carroll 2014

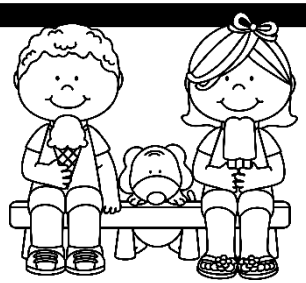

We SCREAM for summerTIME

Name:_____

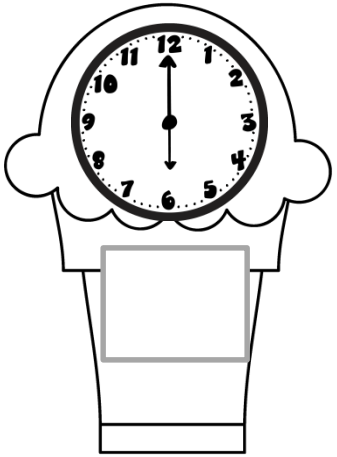

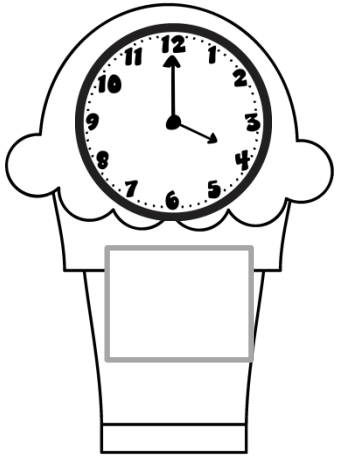

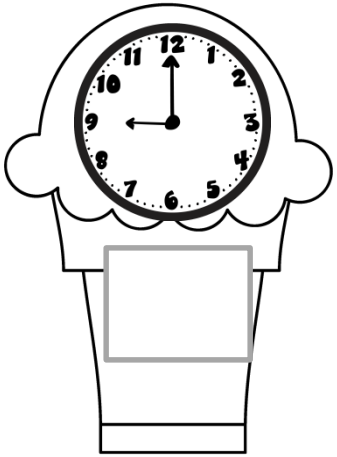

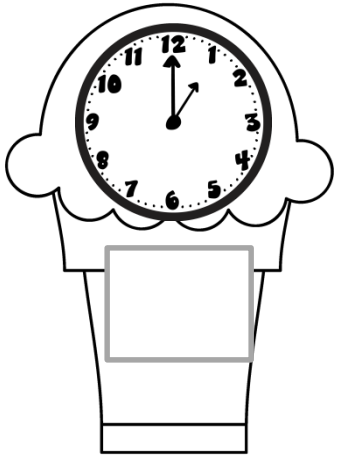

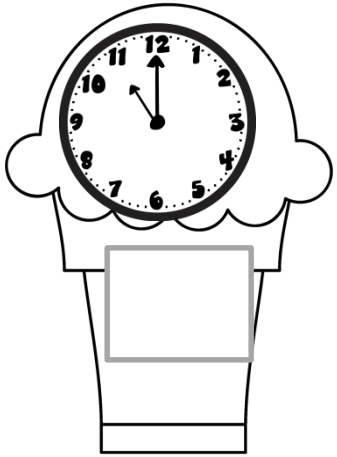

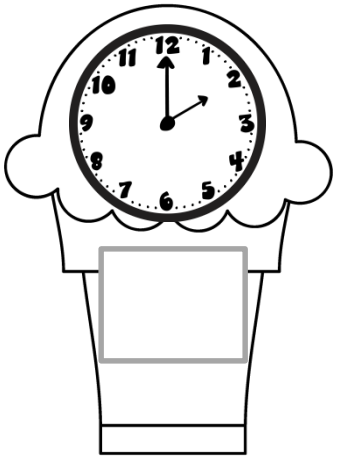

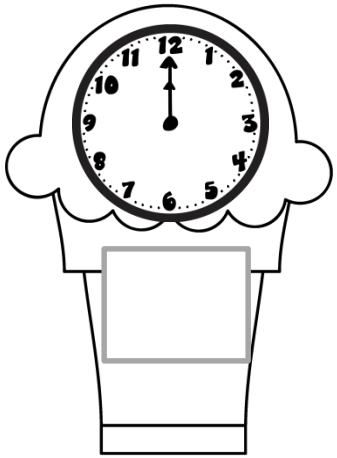

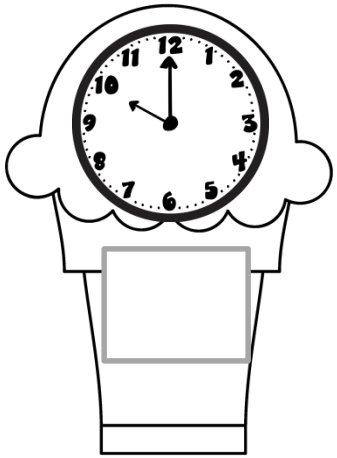

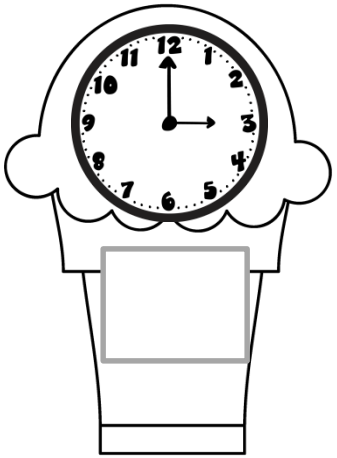

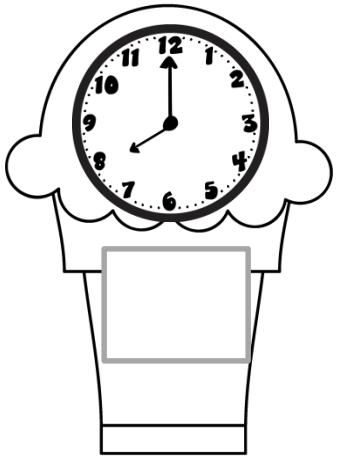

Cut out the digital clocks on the bottom and match them to the analog clocks on the ice cream cones.

12:00	8:00	4:00	10:00	3:00	11:00	6:00	2:00	9:00	1:00

Cara Carroll 2014

Name _____

Color By Coin Picture

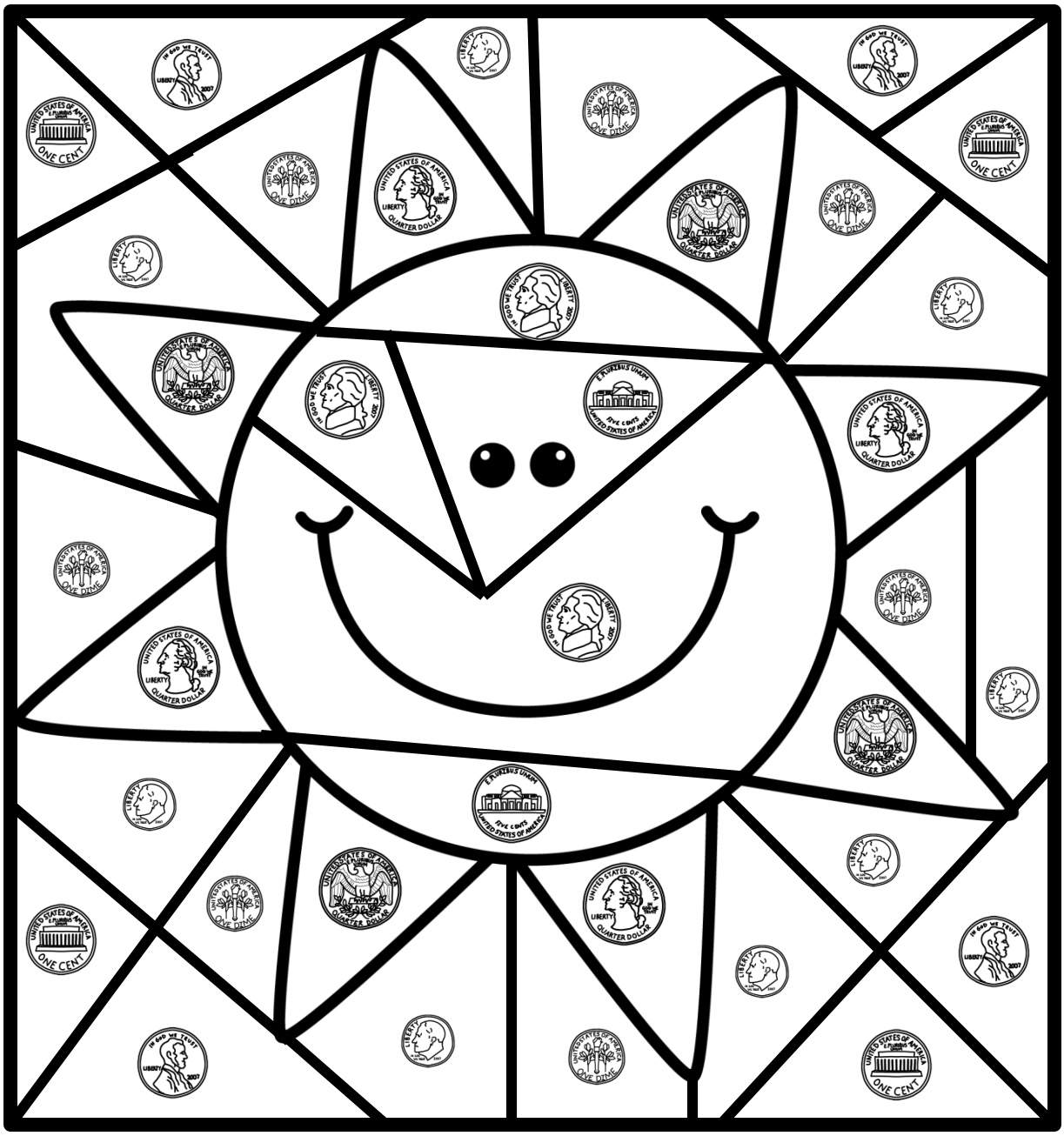

Use the key below to color in the spaces and reveal a picture!

1¢ = blue

5¢ = yellow

10¢ = orange

25¢ = red

© Lauren Thompson @ Mrs. Thompson's Treasures

Name

July

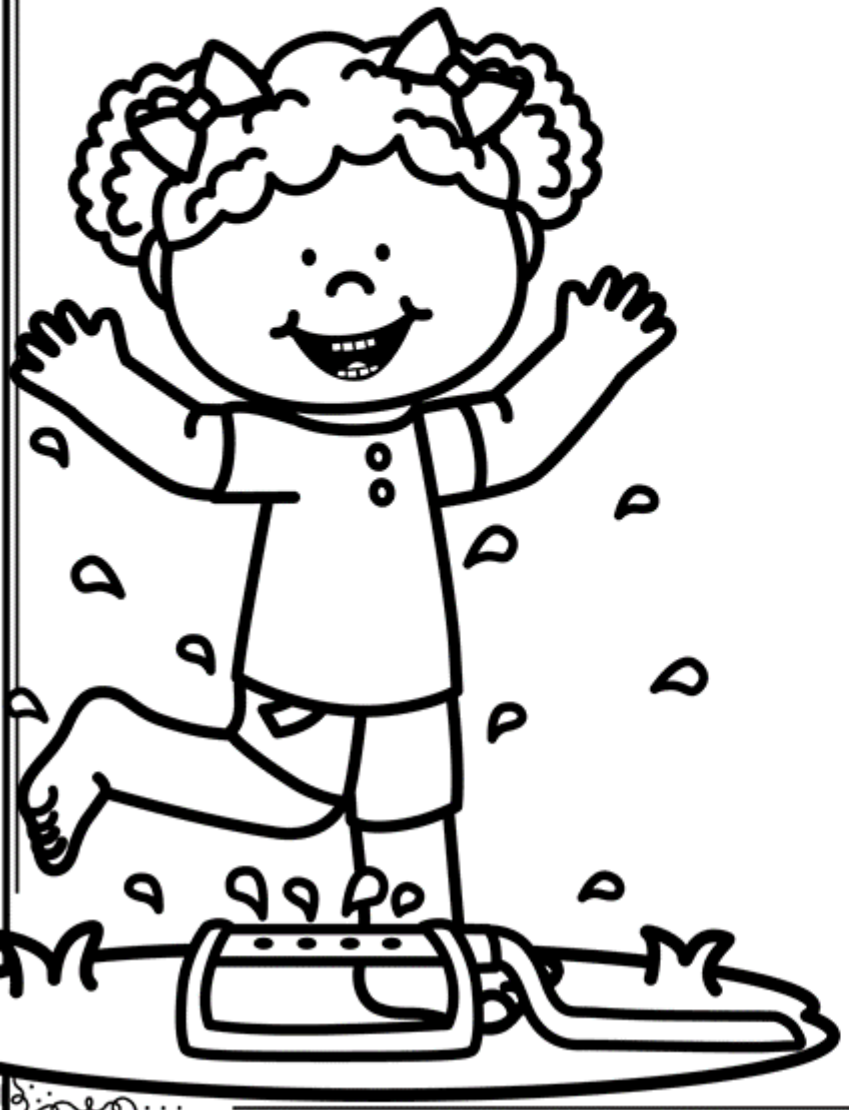

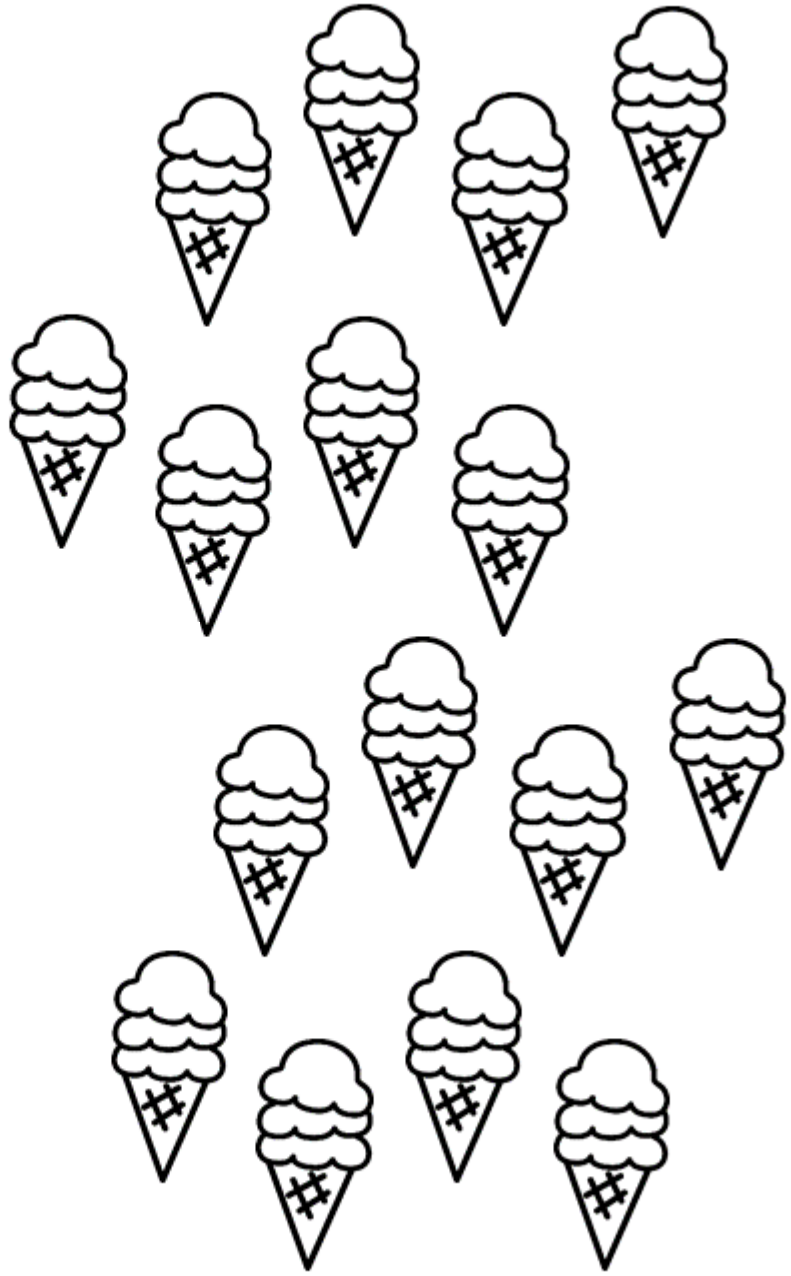

Color one ice cream each NIGHT you read.

©adventures in kinder and beyond

Name

August

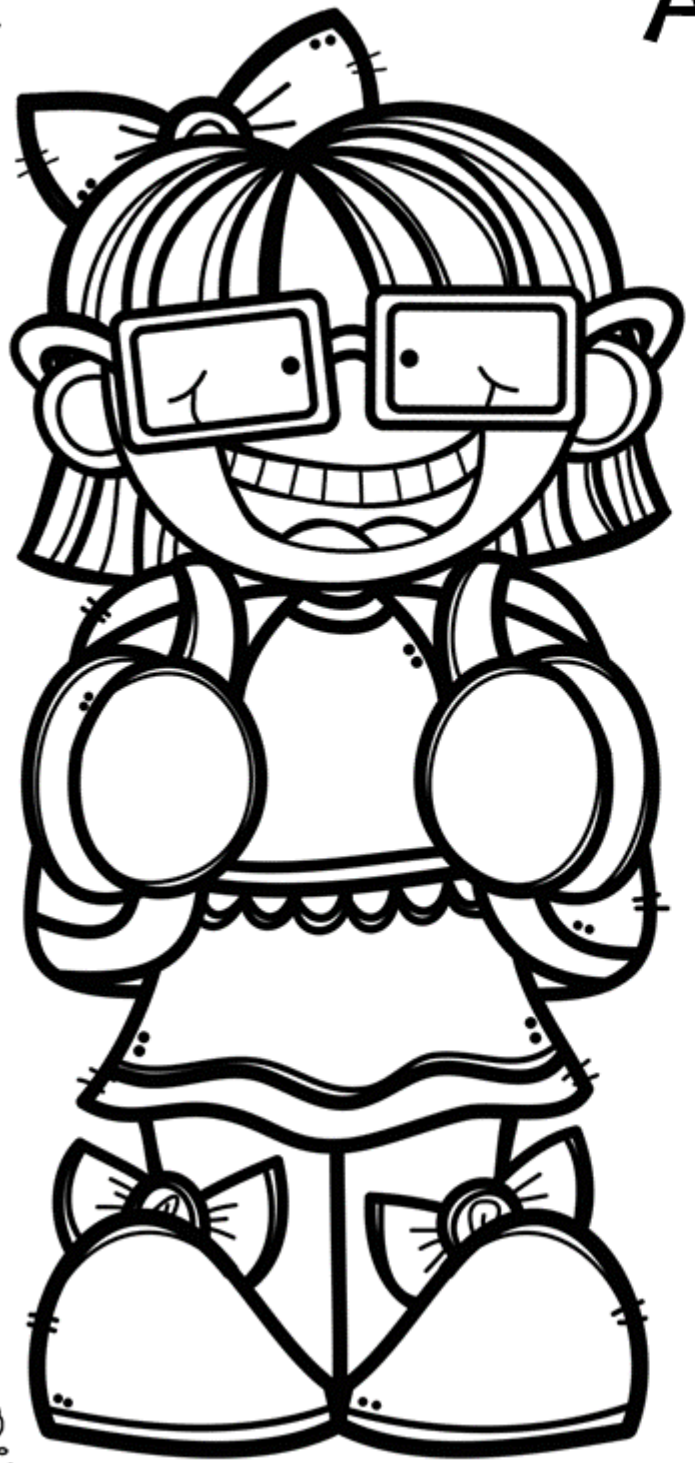

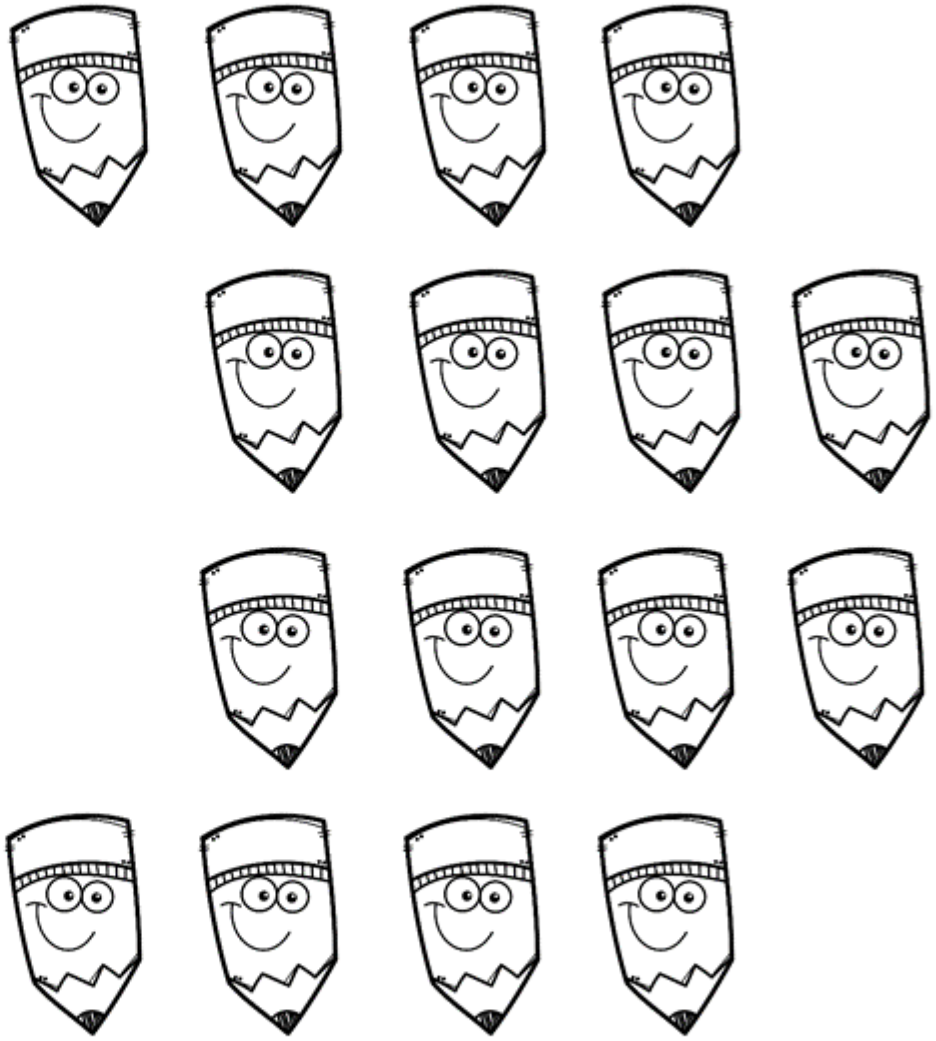

Color one pencil each NIGHT you read.

©adventures in kinder and beyond